Balika Vidyapith Lakhisarai (811311)

Class - III Subject - MATHS

Date -21/06/2021

Ch- Time

BASED ON N.C.E.R.T

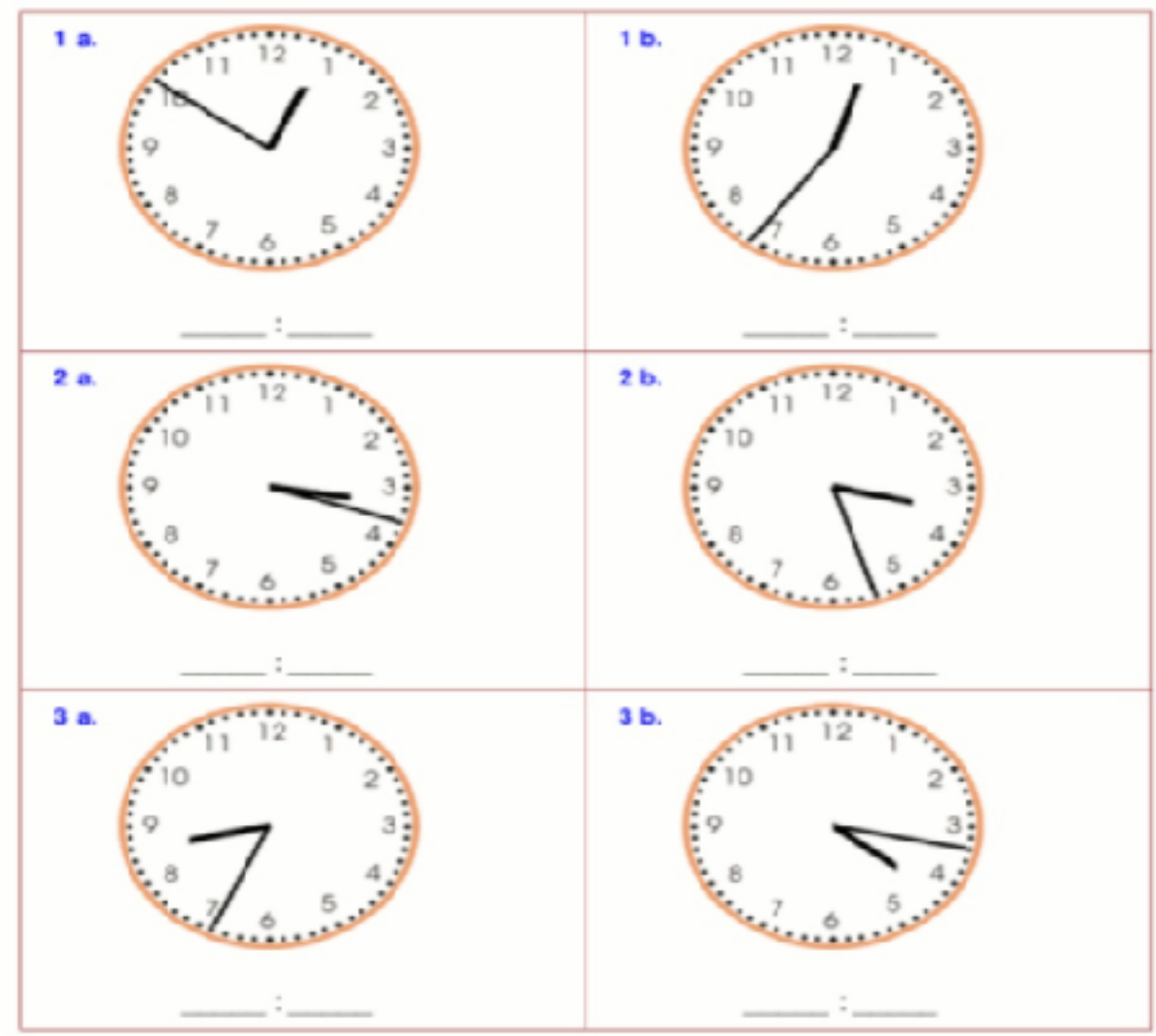

Q. Write the Time with Am and Pm.

Q. Draw the hands on the Clock.

1 a. 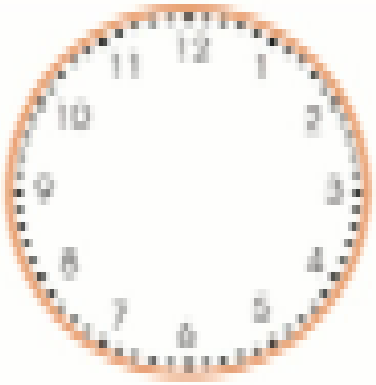 2:59	1 b. 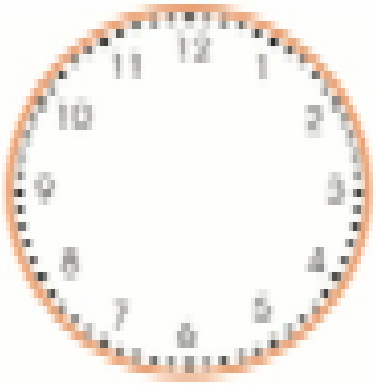 4:57
2 a. 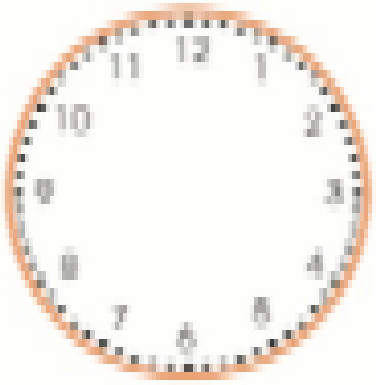 1:43	2 b. 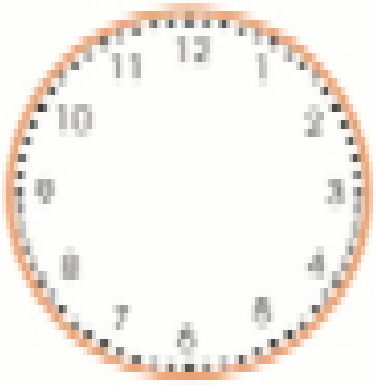 7:57
3 a. 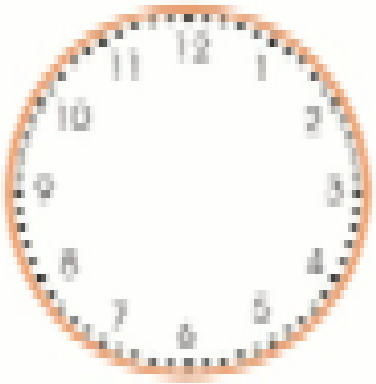 6:04	3 b. 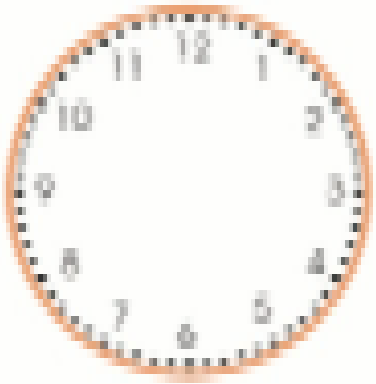 9:35

Q. Match the time.

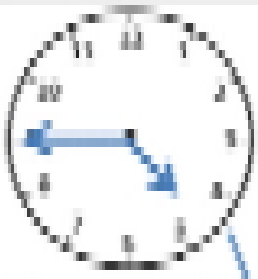	Quarter past 5	5:15
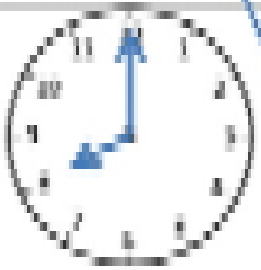	3 o'clock	4:45
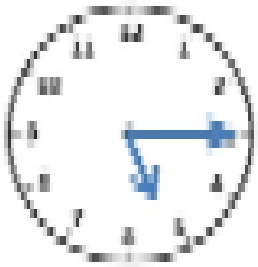	Quarter to 5	3:00
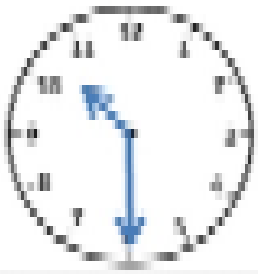	8 o'clock	10:30
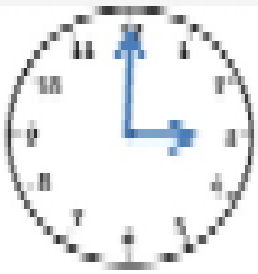	Half past 10	8:00

******** (Bikash kumar)